

Tên (Name): _____


05/09/09

Xin Phụ Huynh Ký Tên: _____

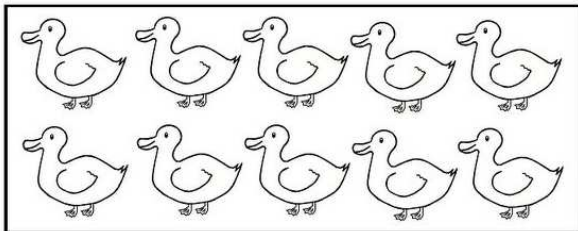
Bài Ôn Số Học Review Lesson

Draw a line from each number to the matching set of objects.

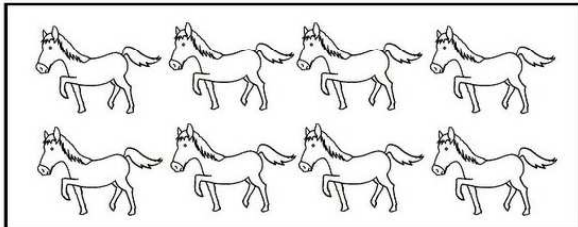
10




9




3



8



4



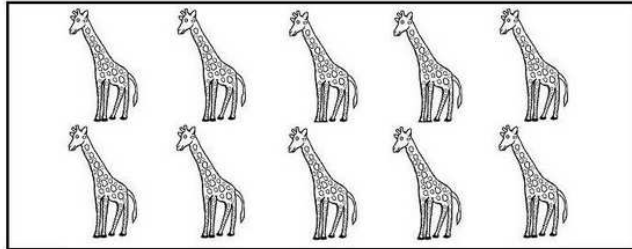
Tên (Name): _____

05/09/09

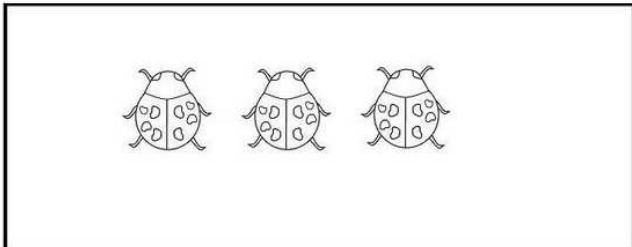
Xin Phụ Huynh Ký Tên: _____

Draw a line from each number to the matching set of objects.

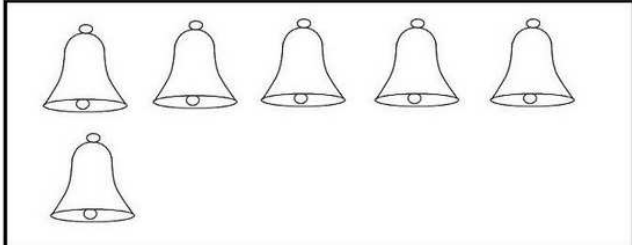
6




4



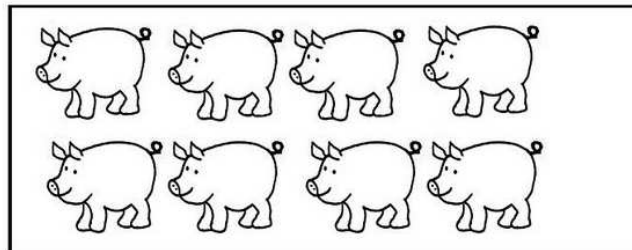
8



10



3




Tên (Name): _____

05/09/09


Xin Phụ Huynh Ký Tên: _____

Draw a line from each number to the matching set of objects.

7




1



5



9



4



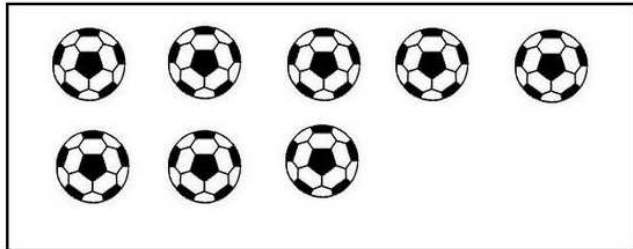
Tên (Name): _____

05/09/09

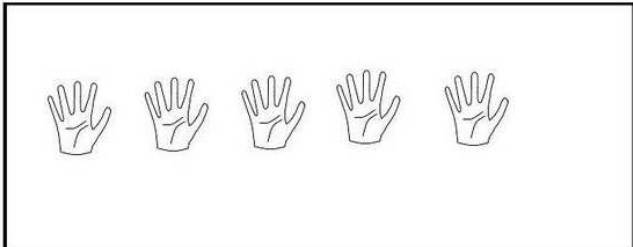
Xin Phụ Huynh Ký Tên: _____

Draw a line from each number to the matching set of objects.


9



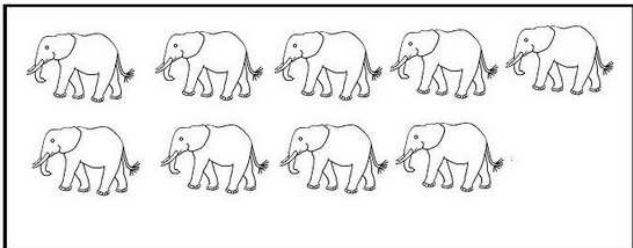
2



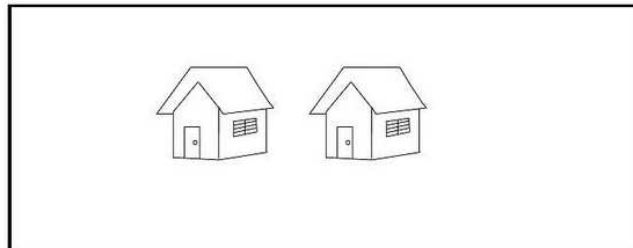
5



8



4




Tên (Name): _____

05/09/09


Xin Phụ Huynh Ký Tên: _____

Draw a line from each number to the matching set of objects.

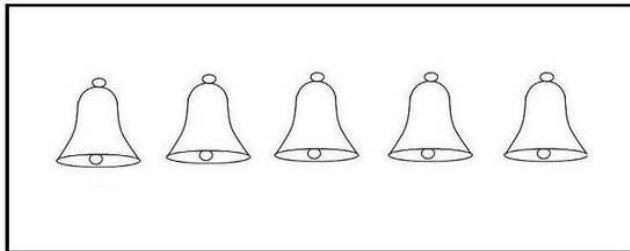
7



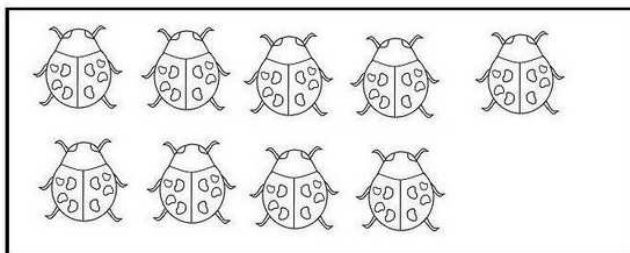
9



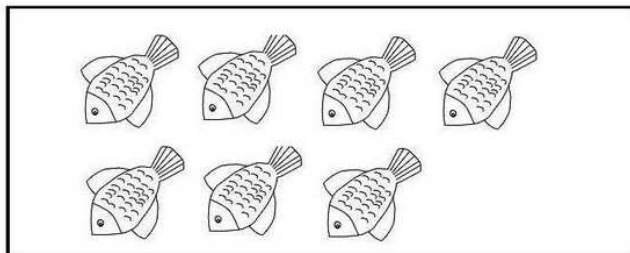
4



5



3



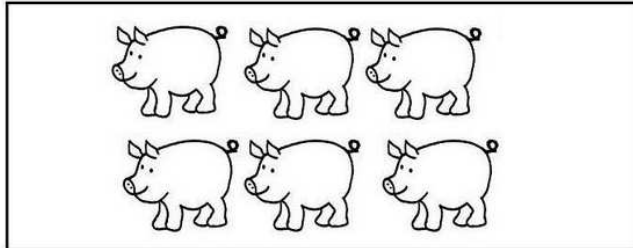
Tên (Name): _____

05/09/09

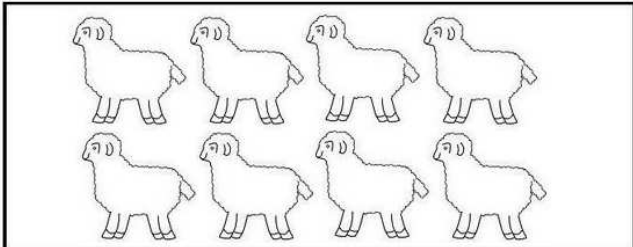
Xin Phụ Huynh Ký Tên: _____

Draw a line from each number to the matching set of objects.

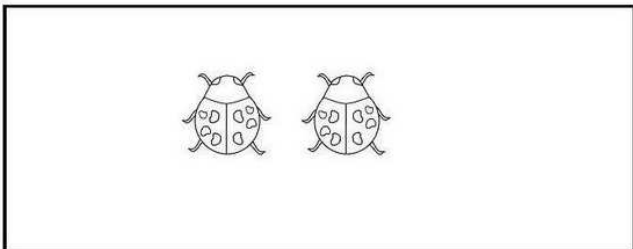
2



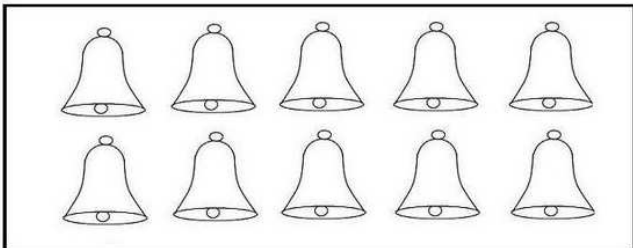
10



7



3



6

